Accelerated Math

Name: _____

1						+
2						=
3						÷
4						×
5						−
6						%

© Shannon Yerby 2008

Accelerated Math

Name: _____

1						+
2						=
3						÷
4						×
5						−
6						%

© Shannon Yerby 2008

Accelerated Math

Name: _____

1						+
2						=
3						÷
4						×
5						−
6						%

© Shannon Yerby 2008

Accelerated Math

Name: _____

1						+
2						=
3						÷
4						×
5						−
6						%

© Shannon Yerby 2008